# Make Ten

Directions: Count how many more counters make ten. Write the number in the box.

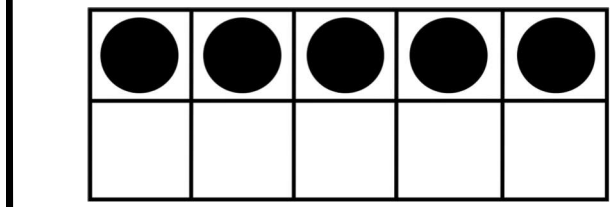

5+ ☐ =10

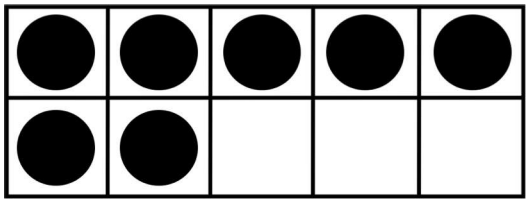

7+ ☐ =10

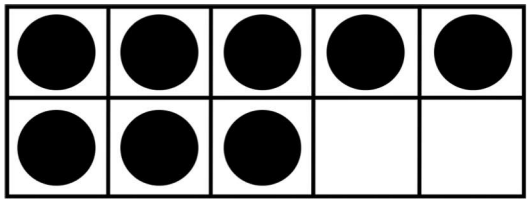

8+ ☐ =10

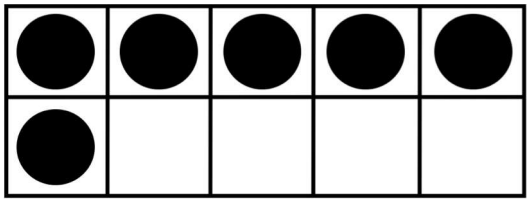

6+ ☐ =10

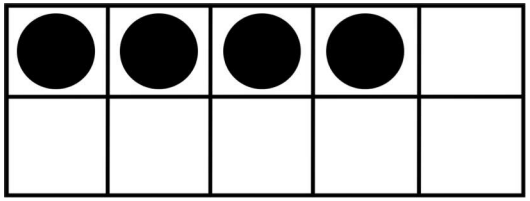

4+ ☐ =10

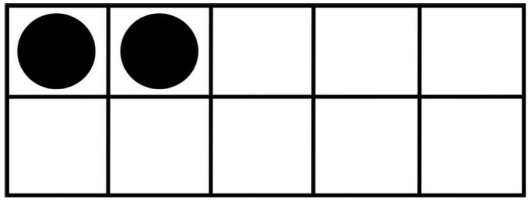

2+ ☐ =10

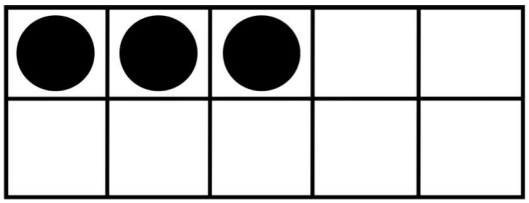

3+ ☐ =10

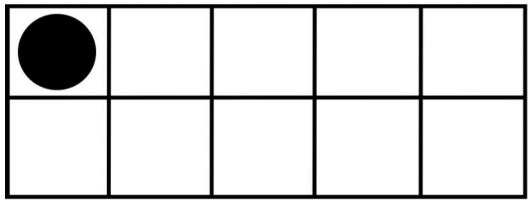

1+ ☐ =10

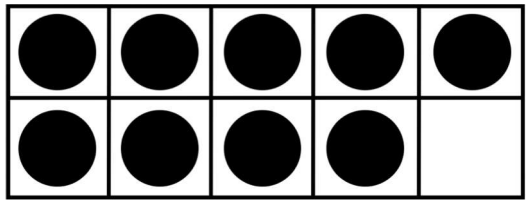

9+ ☐ =10

©Crafty Teacher Link 2020